Please make sure that you print this resource at 100% so that all measurements are correct.
To do this, follow the relevant steps below.

Adobe Reader or Adobe Acrobat

- Adobe Reader is a free PDF viewer, from Adobe. To install a copy of Adobe Reader, go to https://get.adobe.com/uk/reader/.
- Once Adobe Reader is installed, open your PDF.
- Go to File>Print.
- Under 'Page Sizing & Handling', select 'Size'.
- From here, make sure that 'Actual Size' is selected.
- Print this page as a test, making sure that the shape below is the correct size once printed.
- If the test print is correct, print your PDF.

Foxit Reader

- Go to File>Print.
- Set the 'Scaling' to 'None'.
- Print this page as a test, making sure that the shape below is the correct size once printed.
- If the test print is correct, print your PDF.

Web Browser

- If printing from a web browser, such as Chrome, Firefox or Microsoft Edge make sure that your printer is set to print at 100%, either by unticking 'Fit to Page' or selecting 'Actual Size'.

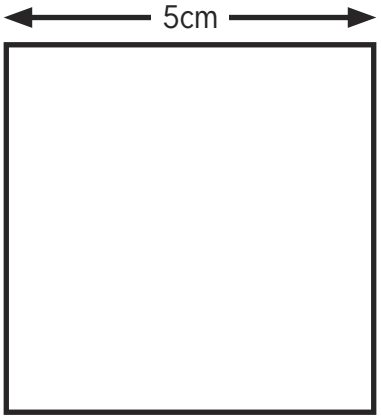

- Print this page as a test, making sure that the shape below is the correct size once printed.
- If the test print is correct, print your PDF.

Chocolate Bar Measuring

Use a ruler to measure the length of each chocolate bar to the nearest centimetre (cm).

A. 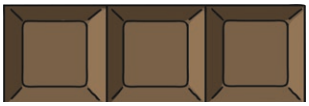 _____cm

B. 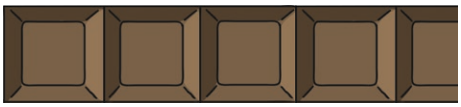 _____cm

C. 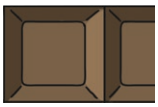 _____cm

D. 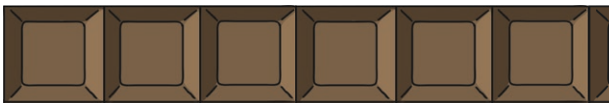 _____cm

E. 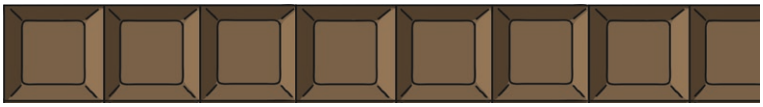 _____cm

Challenge

Put the chocolate bars in order from **smallest** to **largest**.

_____

visit twinkl.com

Chocolate Bar Measuring **Answers**

Use a ruler to measure the length of each chocolate bar to the nearest centimetre (cm).

A. 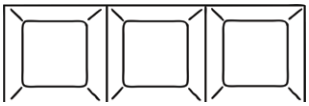 **4**cm

B. 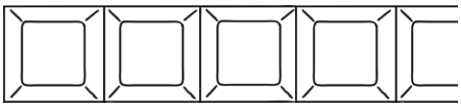 **6**cm

C. 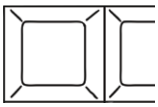 **2**cm

D. 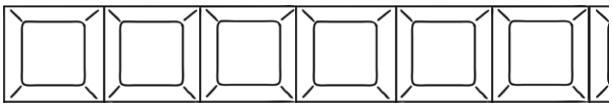 **8**cm

E. 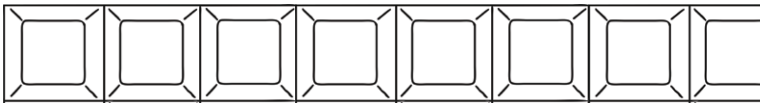 **10**cm

Challenge

Put the chocolate bars in order from **smallest** to **largest**.

C, A, B, D, E

visit twinkl.com

Chocolate Bar Measuring

Use a ruler to measure the length and width of each chocolate bar to the nearest centimetre (cm).

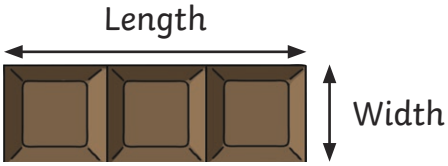

A.

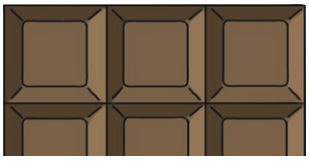

Length _____cm

Width _____cm

B.

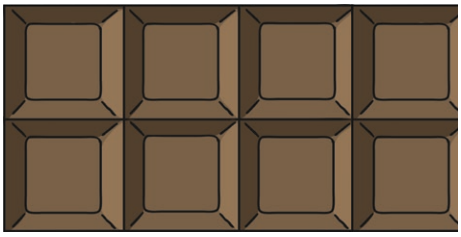

Length _____cm

Width _____cm

C.

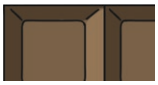

Length _____cm

Width _____cm

D.

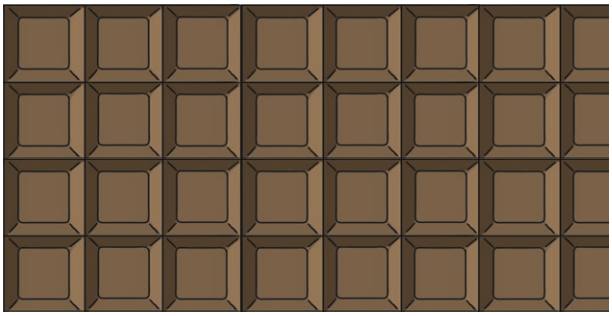

Length _____cm

Width _____cm

E.

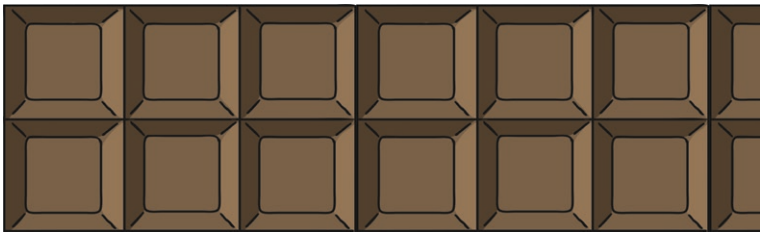

Length _____cm

Width _____cm

Challenge

Tamil says that chocolate bar B is half the length of bar E. Is he correct? Explain how you know.

_____

visit twinkl.com

Chocolate Bar Measuring **Answers**

Use a ruler to measure the length and width of each chocolate bar to the nearest centimetre (cm).

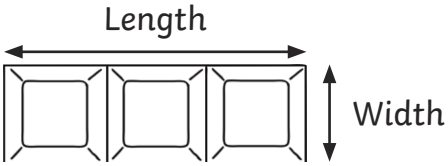

A.

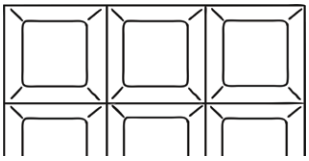

Length **4** cm

Width **2** cm

B.

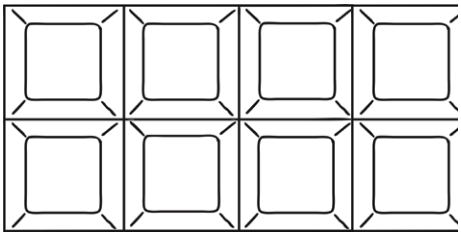

Length **6** cm

Width **3** cm

C.

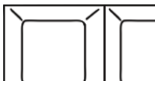

Length **2** cm

Width **1** cm

D.

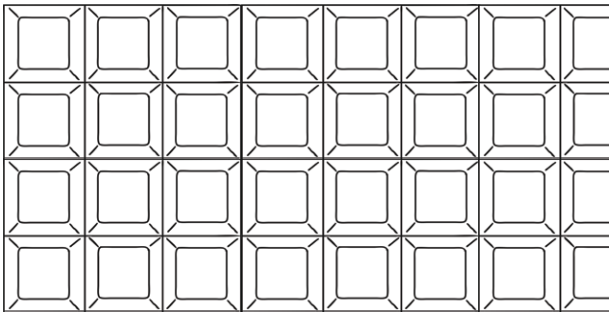

Length **8** cm

Width **4** cm

E.

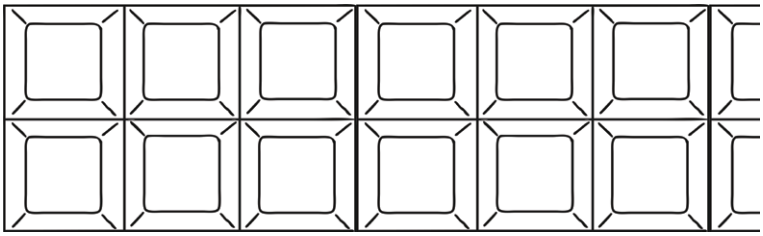

Length **10** cm

Width **3** cm

Challenge

Tamil says that chocolate bar B is half the length of bar E. Is he correct? Explain how you know.

Tamil is not right as half of bar E would measure 5cm long and bar B measures 6cm long. Therefore bar B is 1cm longer than half would be.

visit twinkl.com

Chocolate Bar Measuring

Use a ruler to measure the length and width of each chocolate bar to the nearest millimetre (mm).

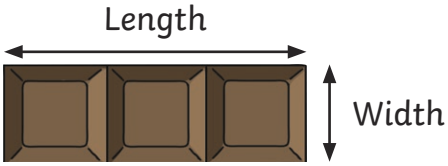

A.

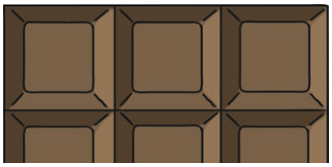

Length _____ mm

Width _____ mm

B.

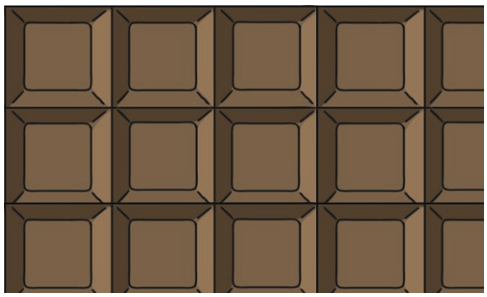

Length _____ mm

Width _____ mm

C.

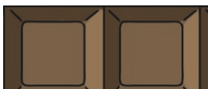

Length _____ mm

Width _____ mm

D.

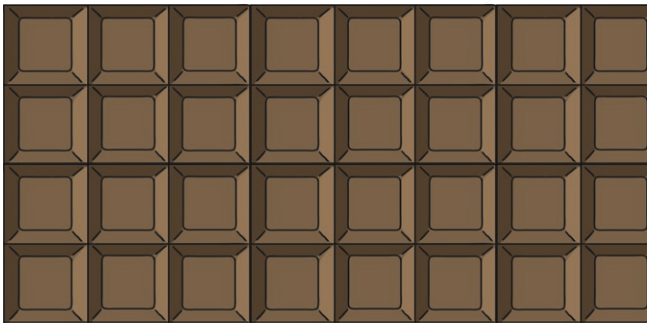

Length _____ mm

Width _____ mm

E.

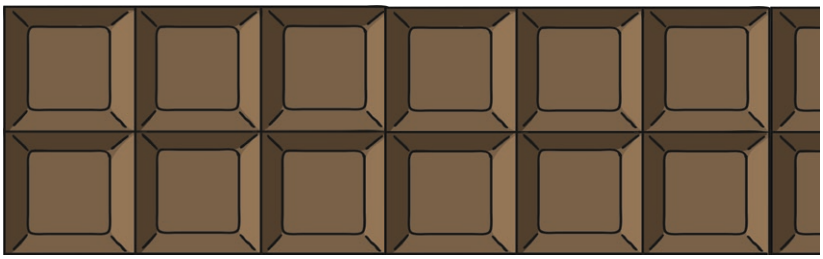

Length _____ mm

Width _____ mm

Challenge

Write the length and width of each bar to the nearest whole cm next to each of your answers.

visit twinkl.com

Chocolate Bar Measuring **Answers**

Use a ruler to measure the length and width of each chocolate bar to the nearest millimetre (mm).

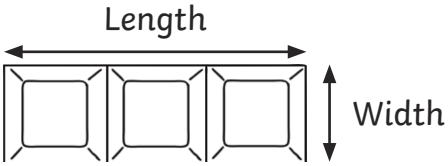

A.

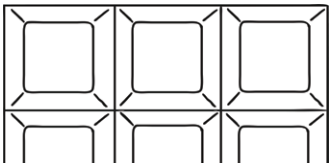

Length **43** mm **4**cm

Width **21** mm **2**cm

B.

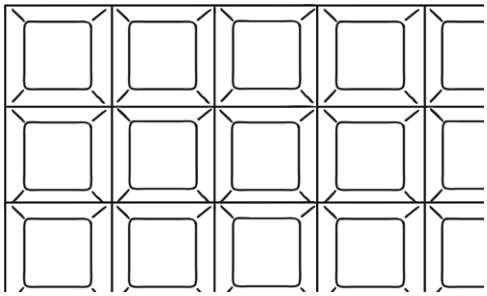

Length **64** mm **6**cm

Width **38** mm **4**cm

C.

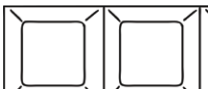

Length **27** mm **3**cm

Width **11** mm **1**cm

D.

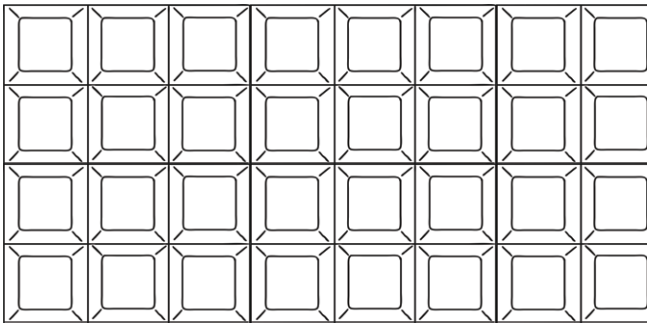

Length **85** mm **9**cm

Width **42** mm **4**cm

E.

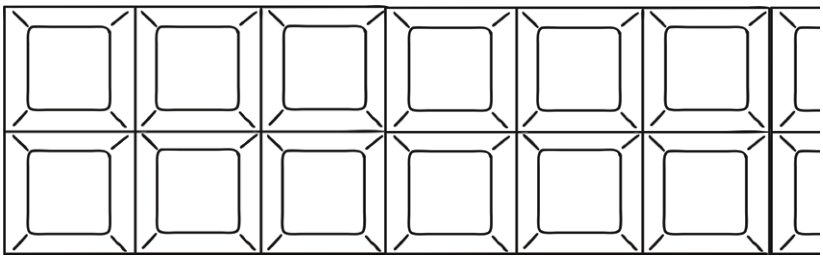

Length **108** mm **11**cm

Width **33** mm **3**cm

Challenge

Write the length and width of each bar to the nearest whole cm next to each of your answers.

visit twinkl.com